Hur stor är volymen? (I)

1 a)

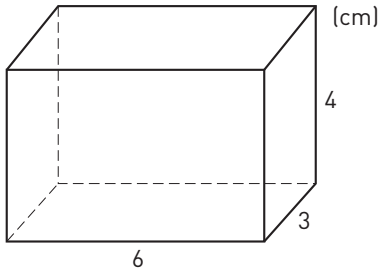

_____

b)

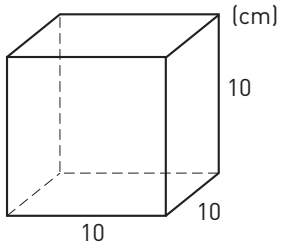

_____

2 a)

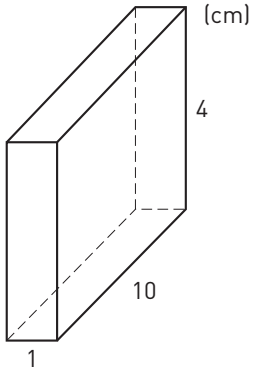

_____

b)

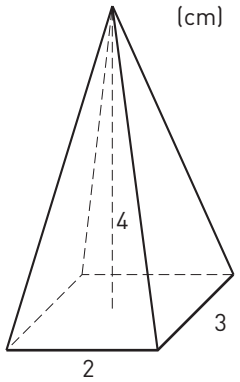

_____

KOPIERING TILLÅTEN © LIBER AB

3 a)

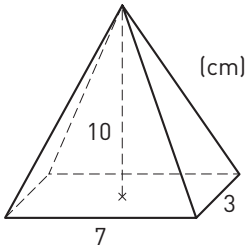

b)

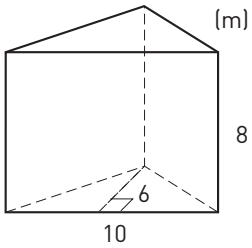

4 a)

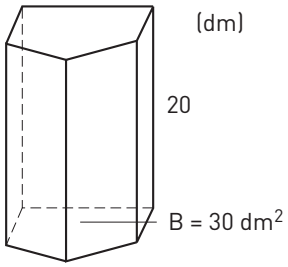

b)

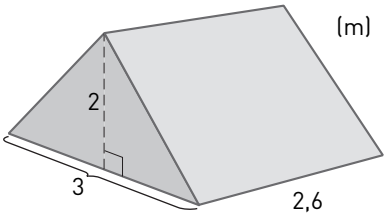

KOPIERING TILLÅTEN © LIBER AB

Hur stor är volymen? (I)

FACIT

1 a) 72 cm^3

b) 1 000 cm^3

2 a) 40 cm^3

b) 8 cm^3

3 a) 70 cm^3

b) 240 m^3

4 a) 600 dm^3

b) 7,8 m^3

KOPIERING TILLÅTEN © LIBER AB