Beräkna längden

I uppgifterna nedan är figurerna likformiga. Beräkna längden av den sträcka som är markerad med *x*.

1

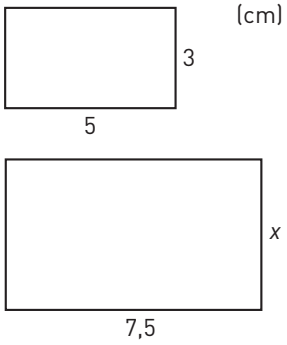

2

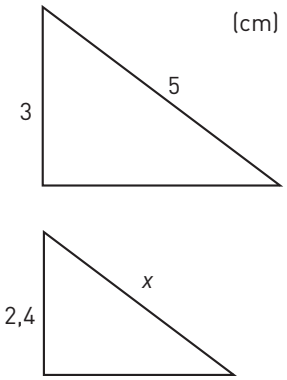

3

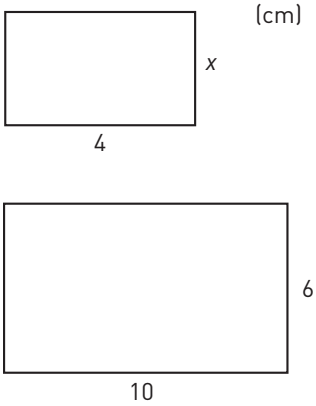

4

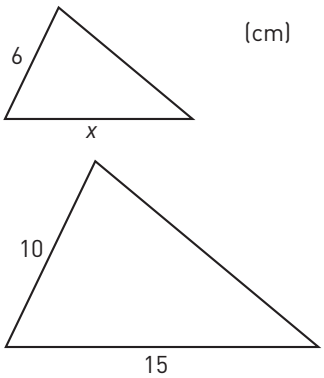

KOPIERING TILLÅTEN © LIBER AB

Beräkna längden

FACIT

1 4,5 cm

$$\left(\frac{x}{3} = \frac{7{,}5}{5}\right)$$

2 4 cm

$$\left(\frac{x}{5} = \frac{2{,}4}{3}\right)$$

3 2,4 cm

$$\left(\frac{x}{6} = \frac{4}{10}\right)$$

4 9 cm

$$\left(\frac{x}{15} = \frac{6}{10}\right)$$

KOPIERING TILLÅTEN © LIBER AB